Elementary Math

Week Three

April 6th to April 10th

Name: _____ Date: _____

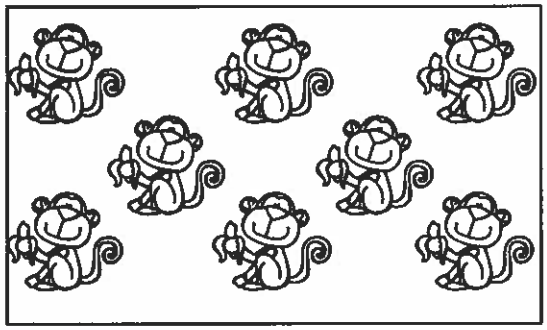

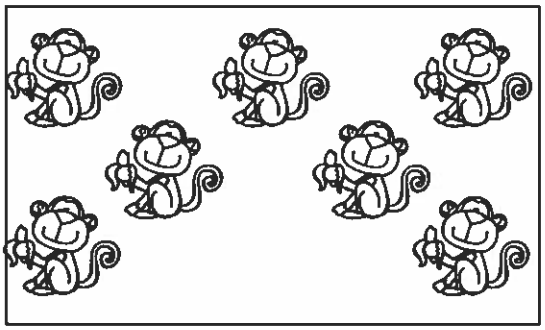

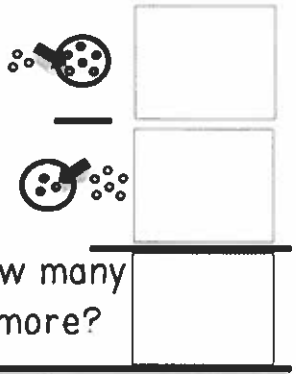

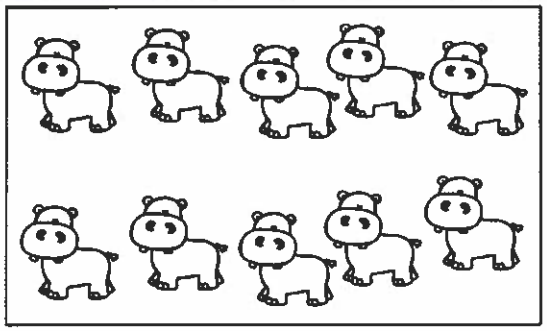

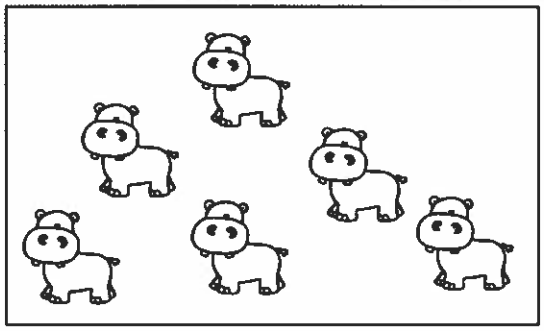

Circle or color the group with more.

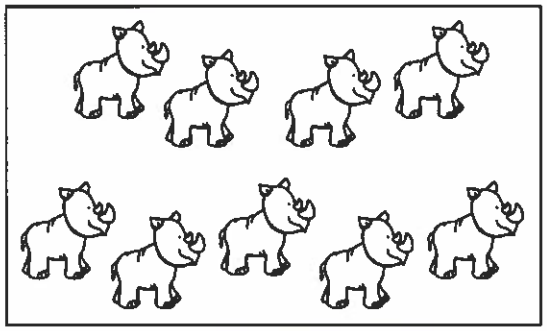

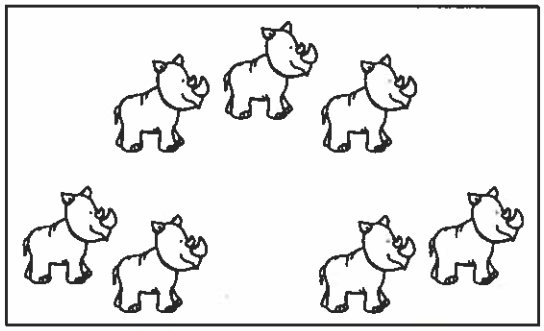

How many more?

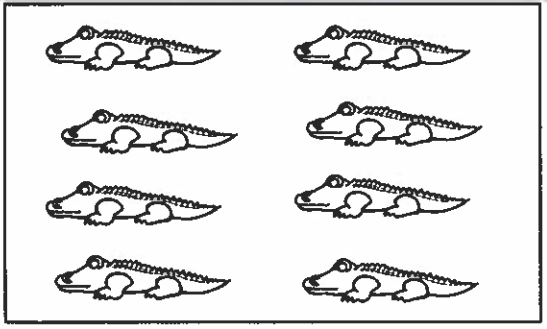

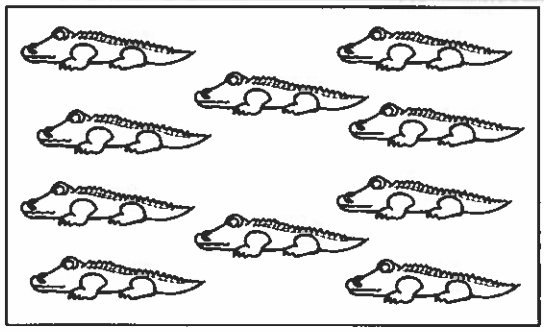

How many more?

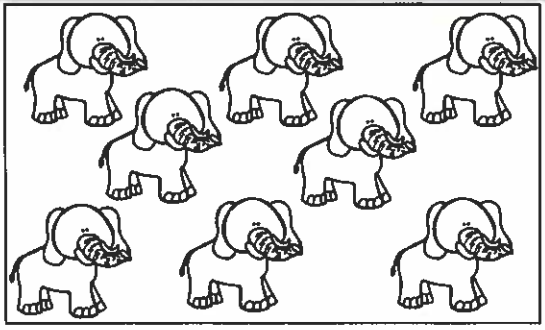

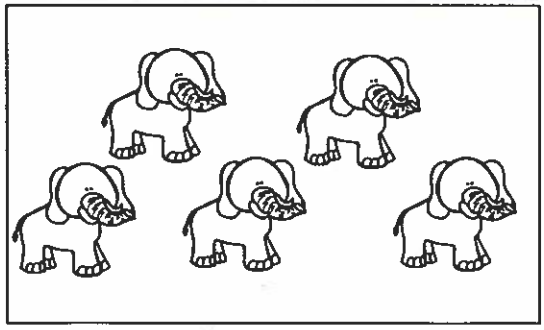

How many more?

How many more?

© Breezy Special Ed

Name: _____ Date: _____

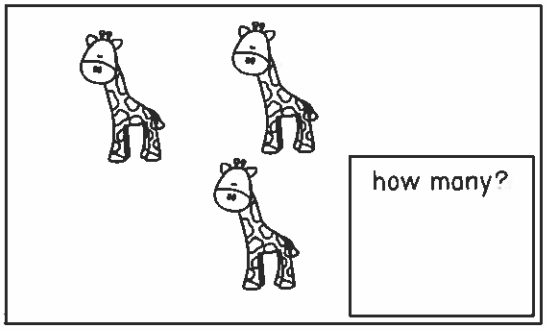

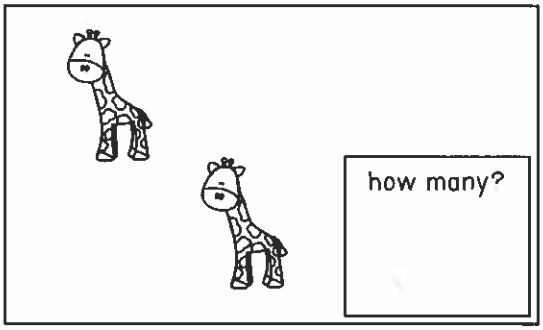

Count and write how many are in each box. Follow the direction about more or less.

= GREEN

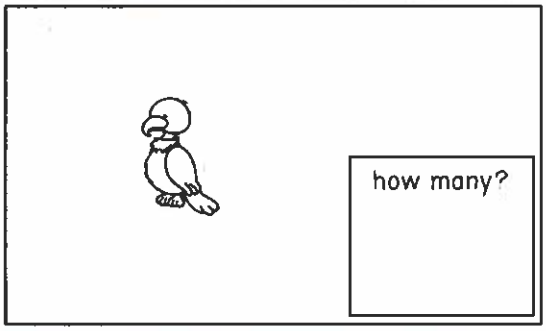

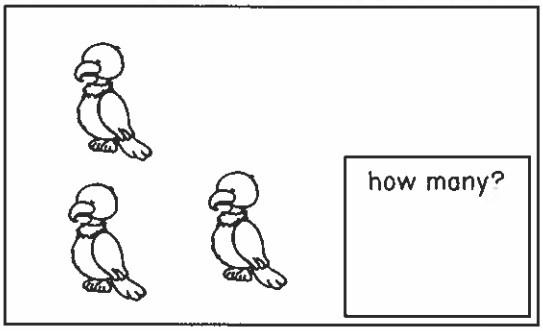

Circle or color the box with more green.

= PURPLE

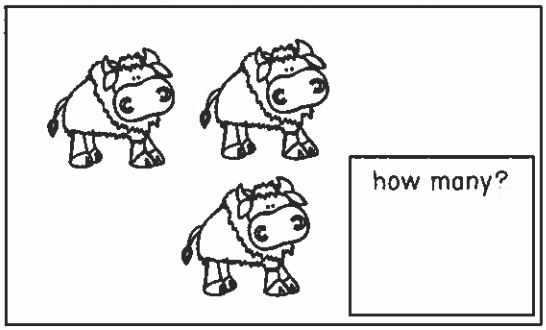

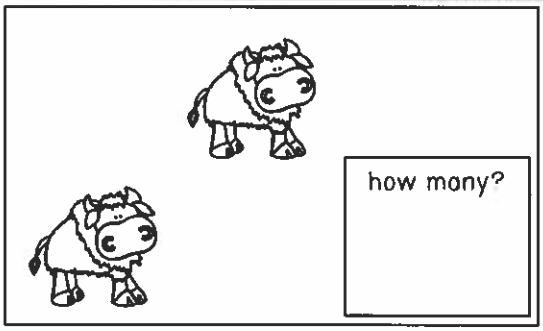

Circle or color the box with more purple.

= RED

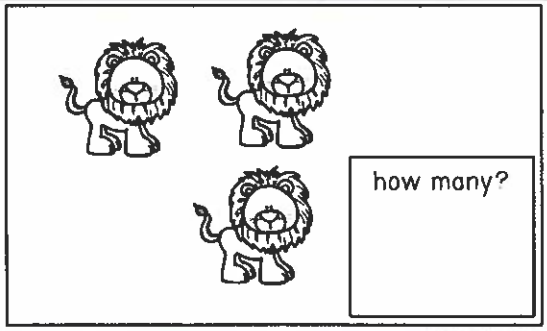

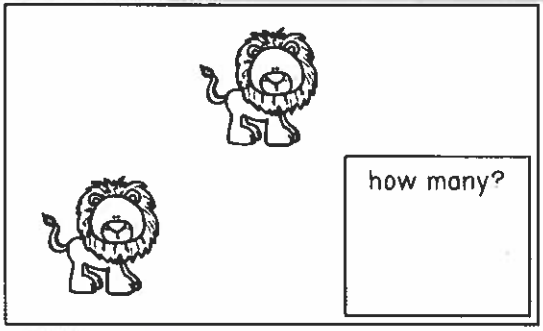

Circle or color the box with more red.

= BLUE

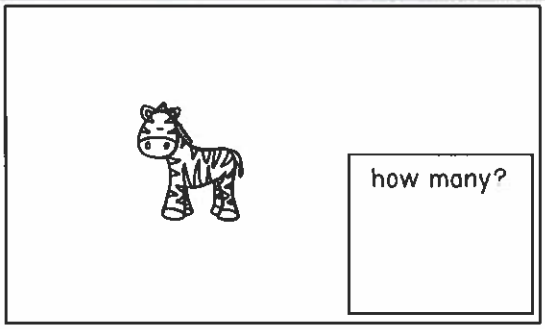

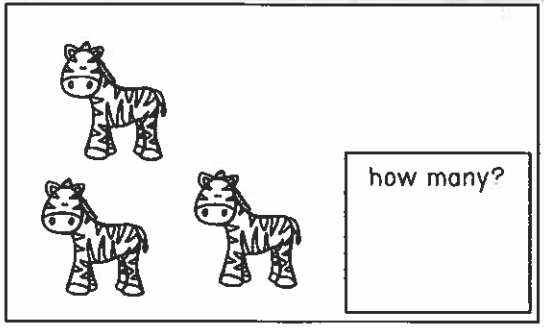

Circle or color the box with more blue.

= YELLOW

Circle or color the box with more yellow.

© Breezy Special Ed

Name: _____ Date: _____

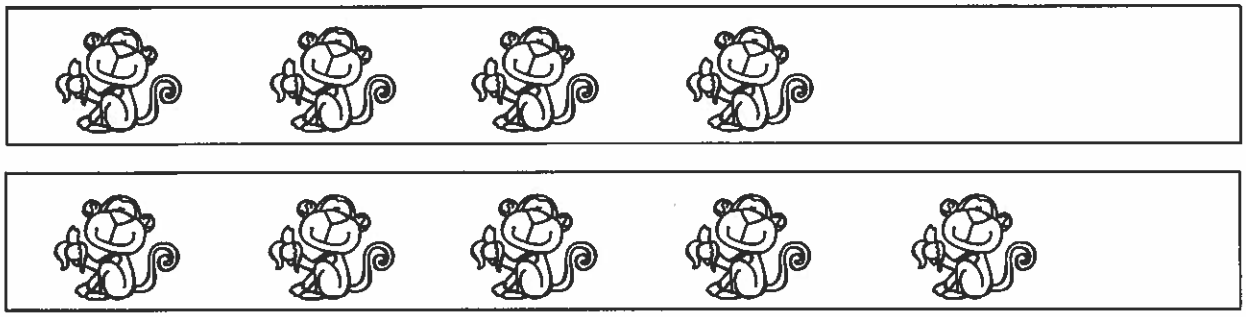

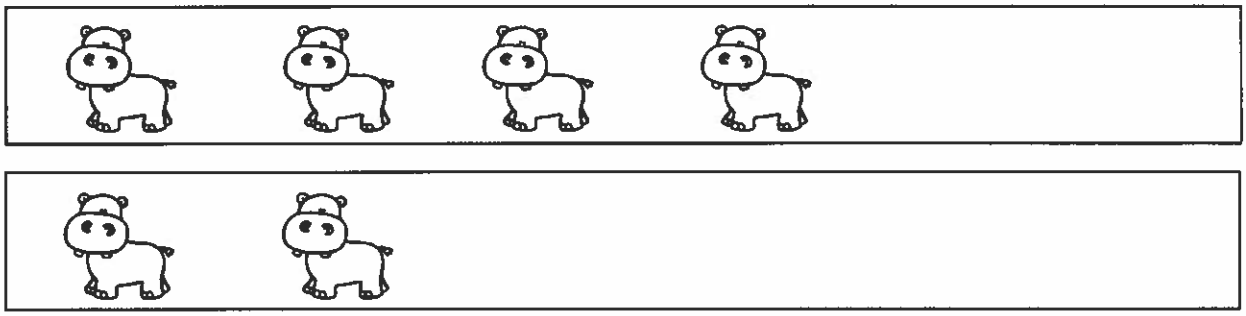

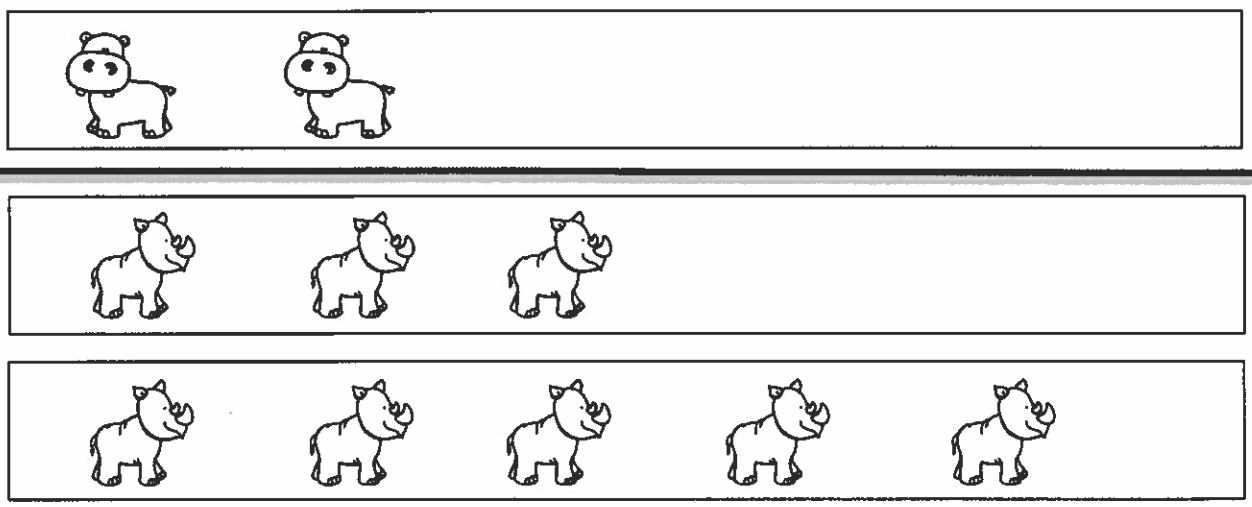

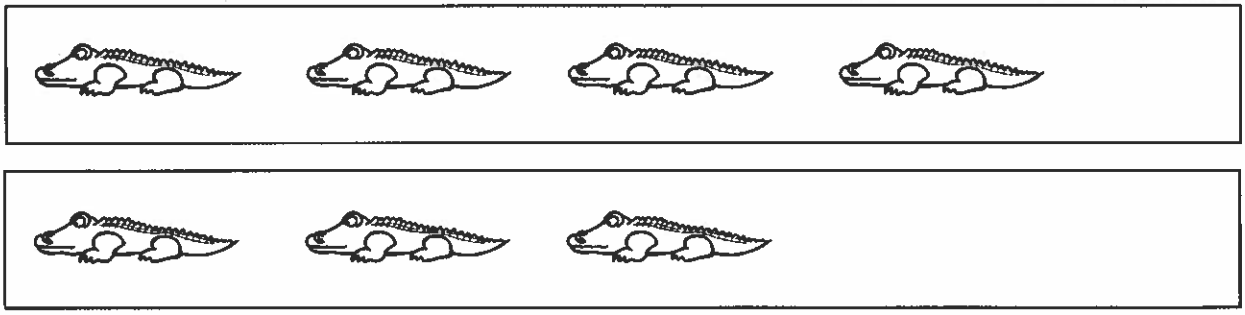

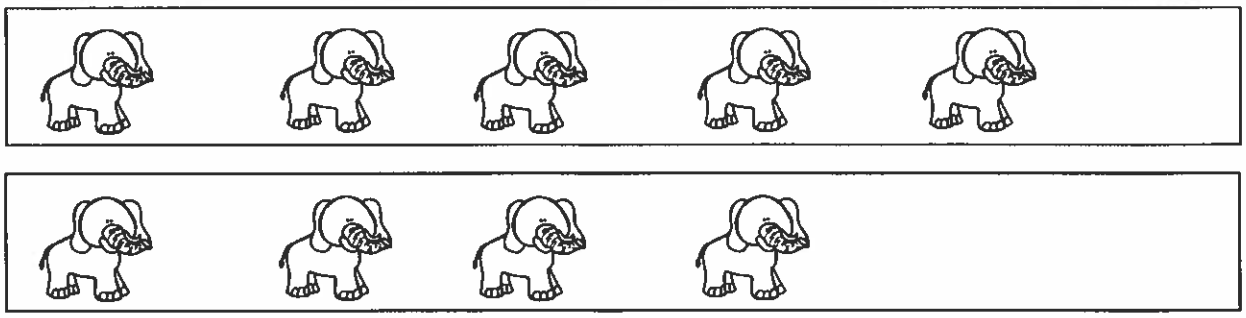

Circle or color the group with more.

© Breezy Special Ed

Name: _____ Date: _____

Identify the bills by circling them with the correct color..

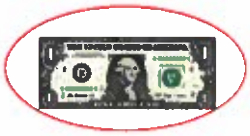

$1 = RED

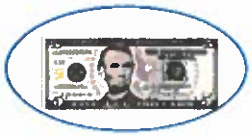

$5 - BLUE

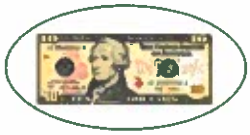

$10 = GREEN

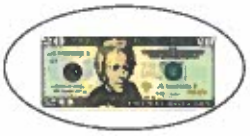

$20 = PURPLE

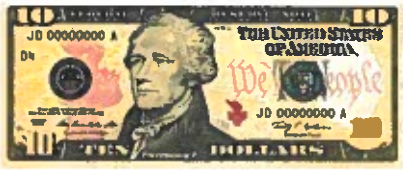

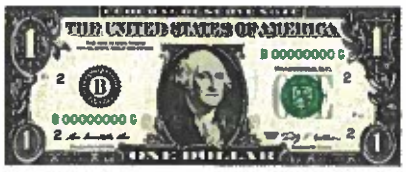

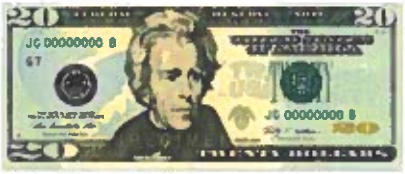

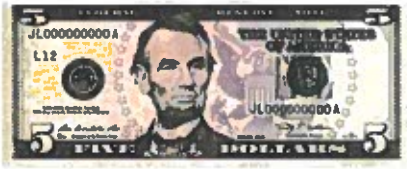

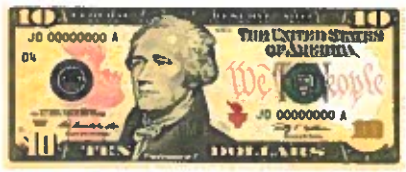

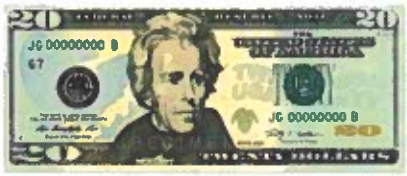

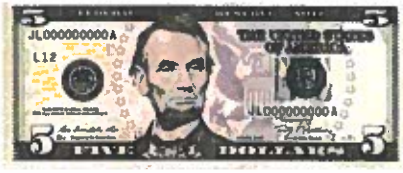

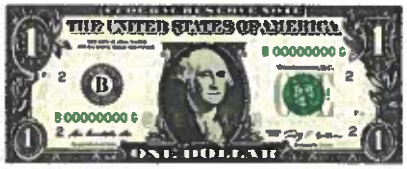

© Breezy Special Ed

Name: _____ Date: _____

Cut and glue the money that matches each item.

Bonus: Write how much money is in each box.

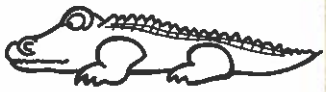

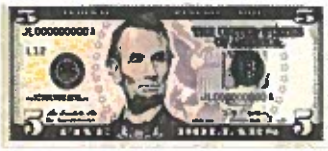

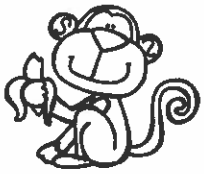

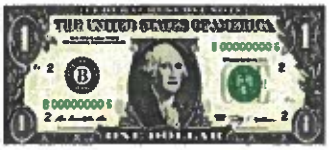

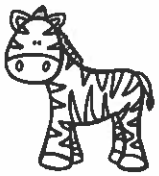

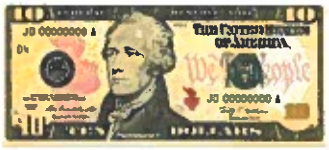

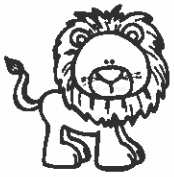

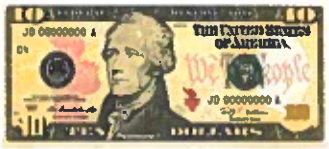

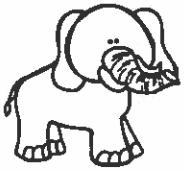

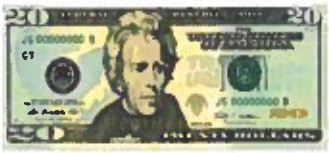

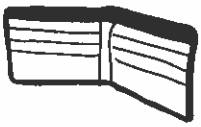

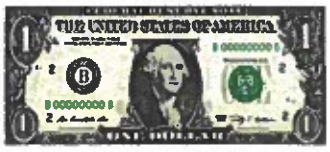

© Breezy Special Ed

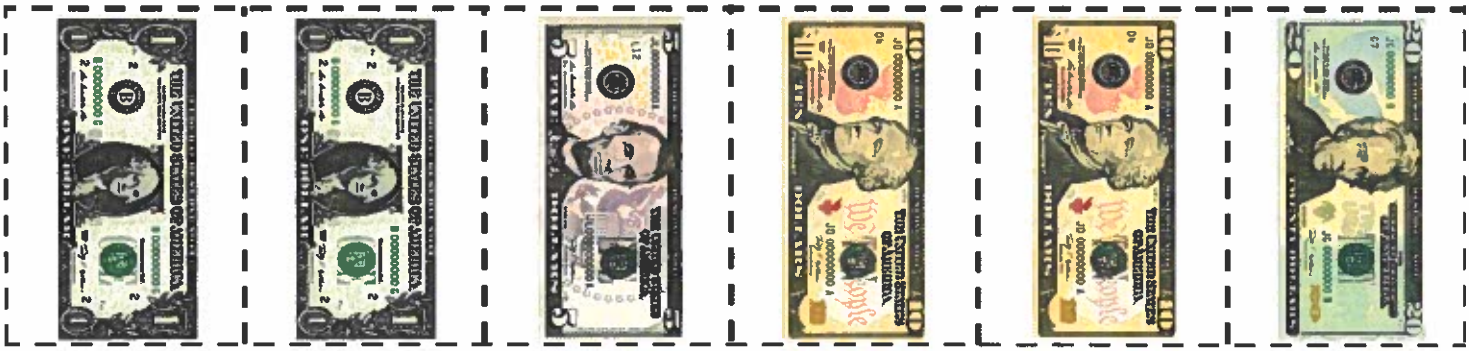