Geography

Name: _____

Use the map to answer the questions.

School 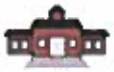

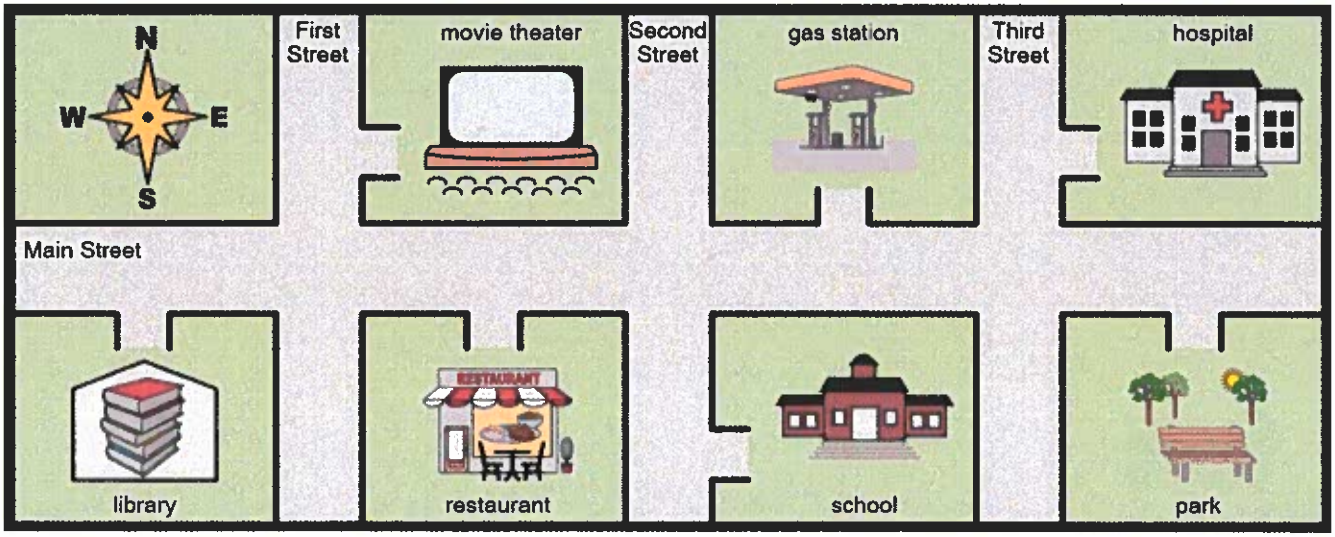

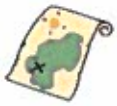

What place is this page about?

school 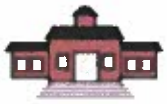

gas station 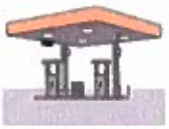

park 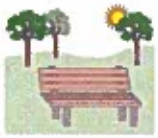

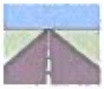

What street is the school on?

Main Street 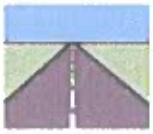

Second Street 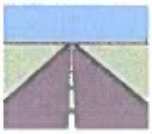

First Street 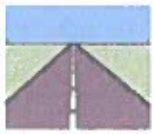

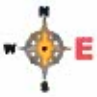

What place is east of the school?

park 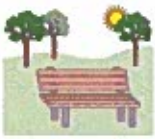

restaurant 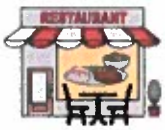

movie theater 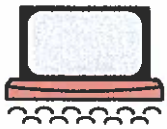

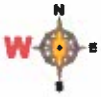

What place is farthest west?

gas station 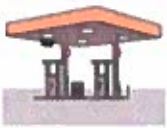

hospital 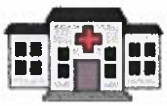

library 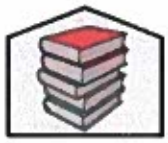

Copyright © 2020 n2y, LLC. All rights reserved. News-2-You®

Geography

Name: _____

Use the map to answer the questions.

School 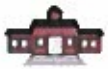

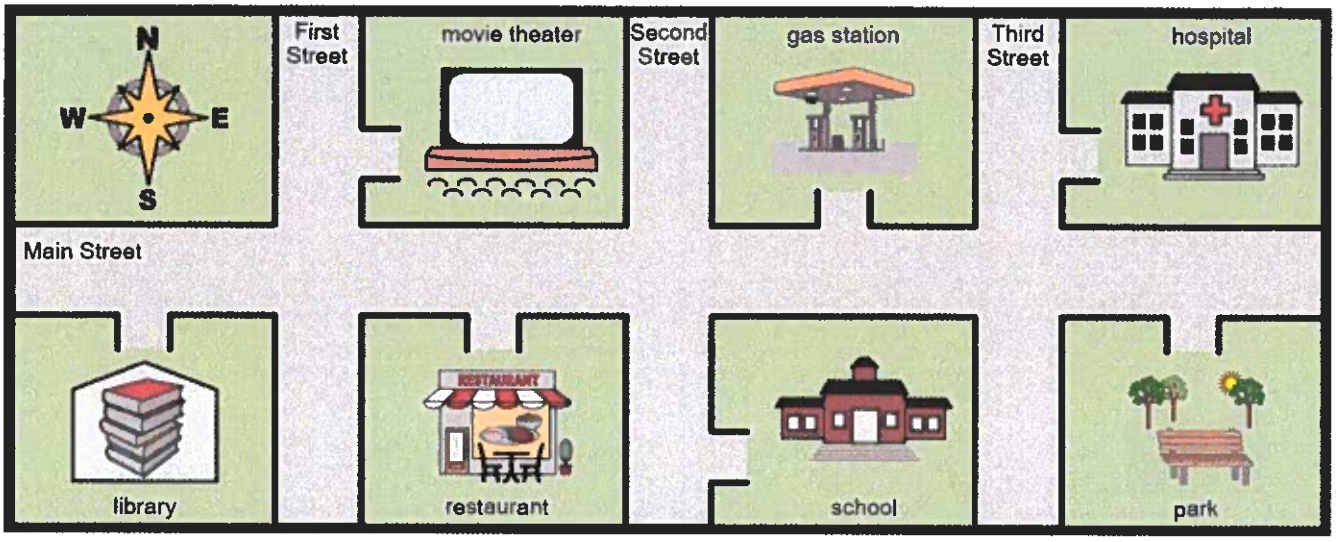

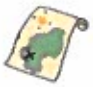
What place is this page about? _____

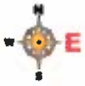
What place is east of the school? _____

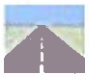
What street is the school on? _____

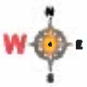
What place is farthest west? _____

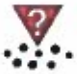
How many places are on Main Street? _____

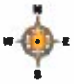
What direction would you travel on Main Street to go from the restaurant to the park? _____

Copyright © 2020 n2y, LLC. All rights reserved. News-2-You®